National Institute of Public Health Training and Research, Mumbai

Sanitary Health Inspector Batch VI (AY 2021-23)

PAPER I

1. Identify the picture: Lung
   a) Name of Organ & Systems
   b) Name any Two Parts & Functions
   c) Diseases affected (any Two)

2. Identify the picture -
   a) Full form of VVM
   b) How many types / stages of VVM are there?
   c) What Is a VVM used for?

3.

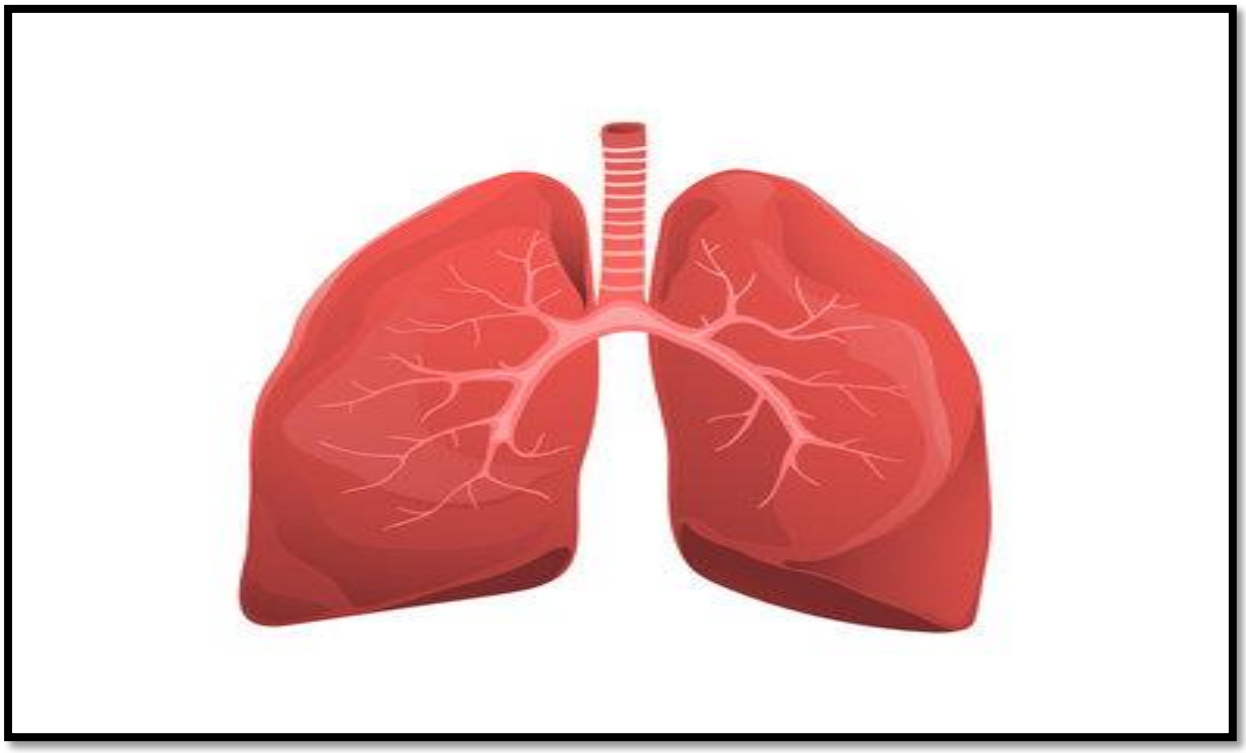

Identify the picture - Exercise
   a) Importance of exercise (any three)
   b) Types of exercise
   c) Rules for exercise

4.

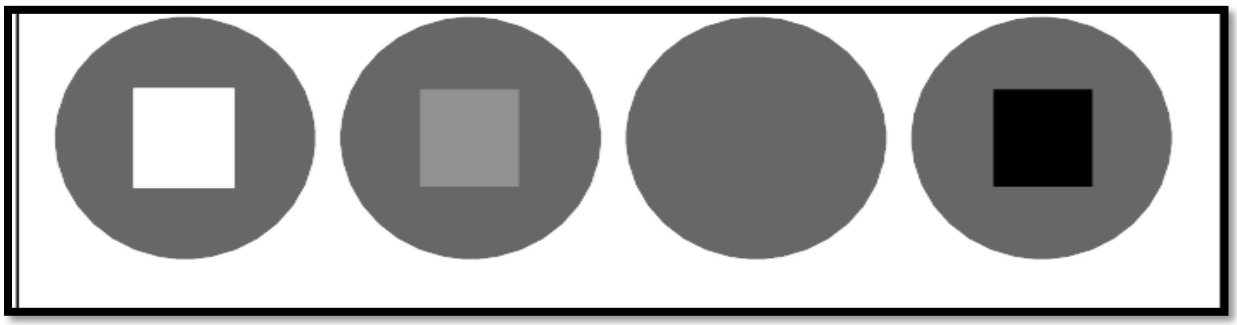

Identify the Procedure: - Handwashing
   a. Name
   b. How many stapes as per WHO
   c. Purpose (any two)
   d. Disease Caused

5.

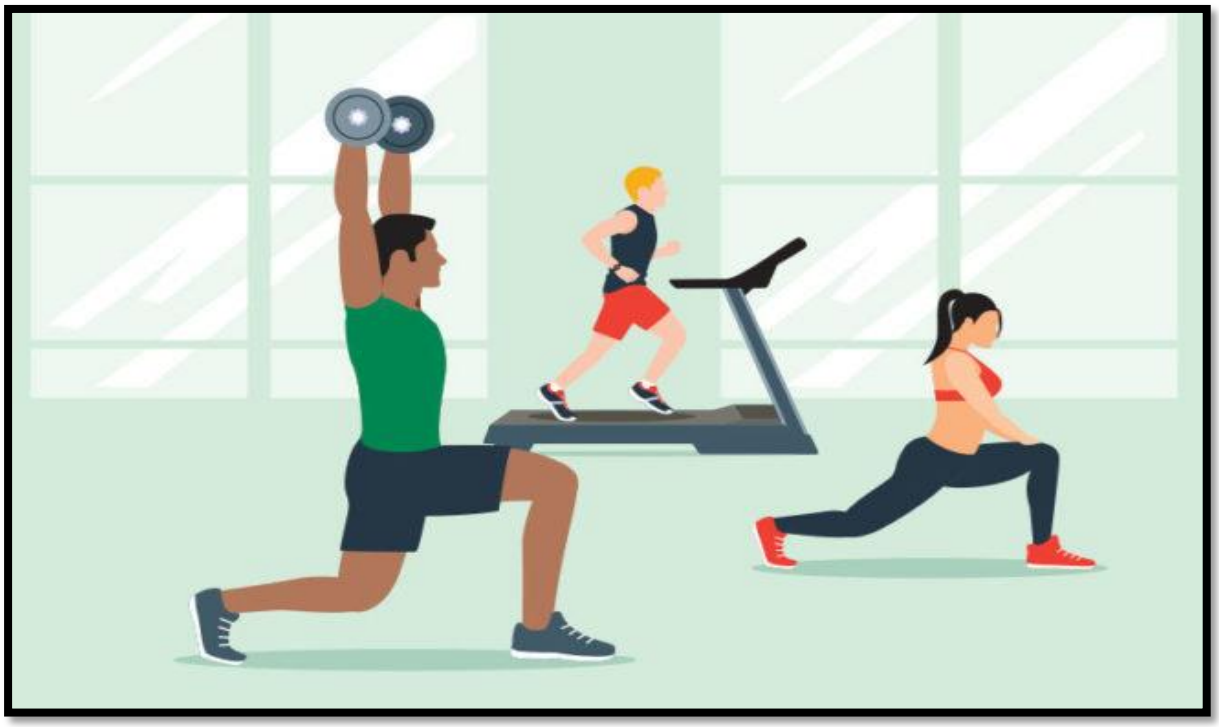

Identify the picture – Polio
   a) Name of vaccine
   b) Given for which Disease
   c) Dose & site of Vaccine

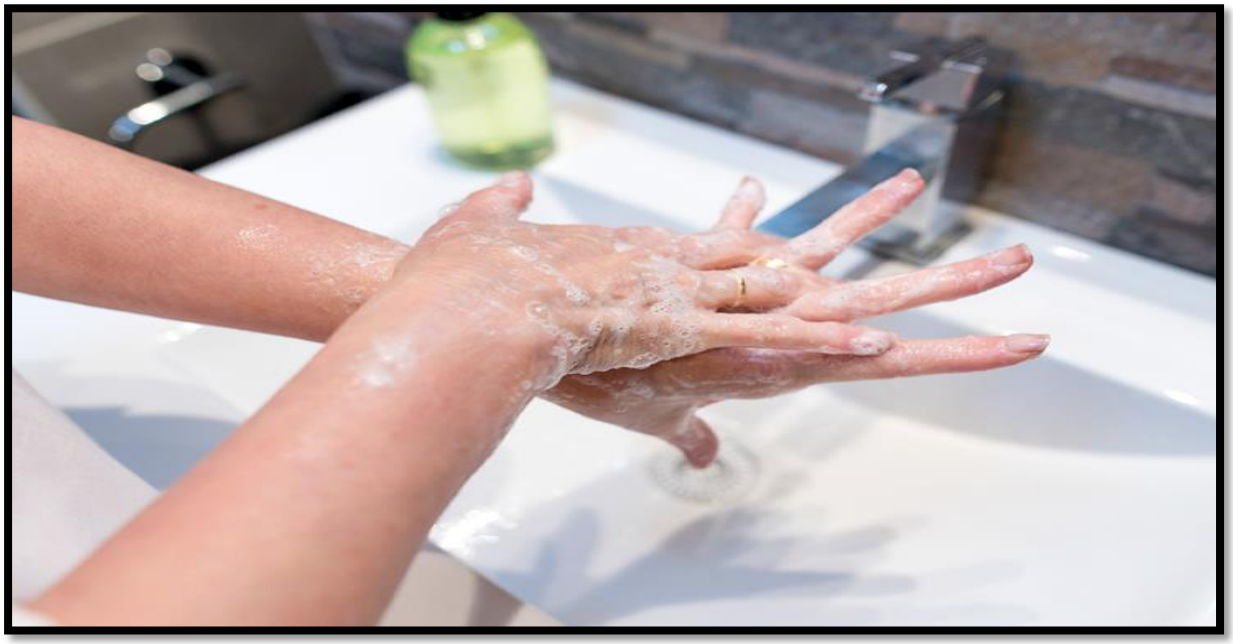

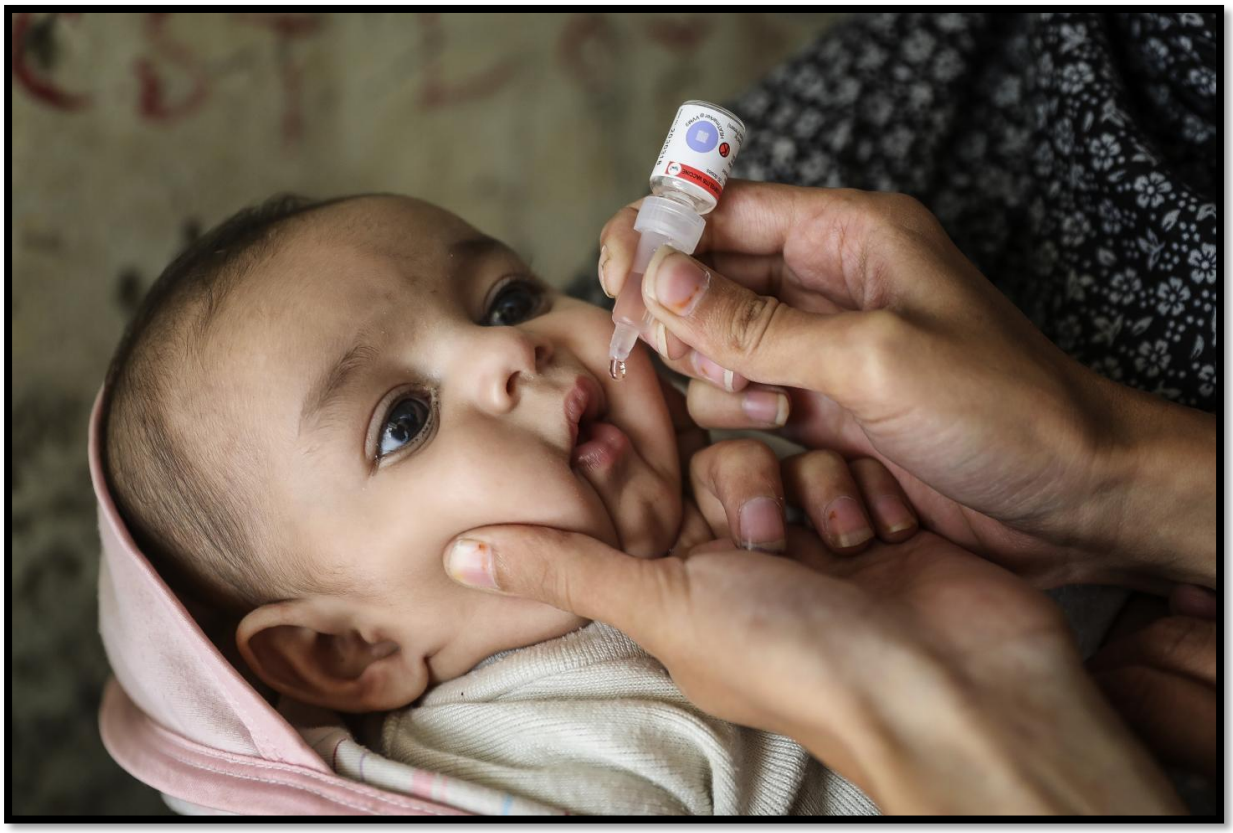

Paper II

1. Identify the picture: Puncher Wound

    a) Name of the Condition –
    b) Type -
    c) How to treat –

2. Identify the picture: - Thermometer

    a) Name of the device & Used for
    b) Parts
    c) Temperature Conversion Formula of Celsius

3. Identify the picture: Malaria

    a) Caused by Which Mosquito
    b) signs ans Symptoms (any Two)
    c) Prevention

4. Identify the picture - CPR

    a) Name of the Procedure
    b) What is “ABC”
    c) What is One First Aider

5.

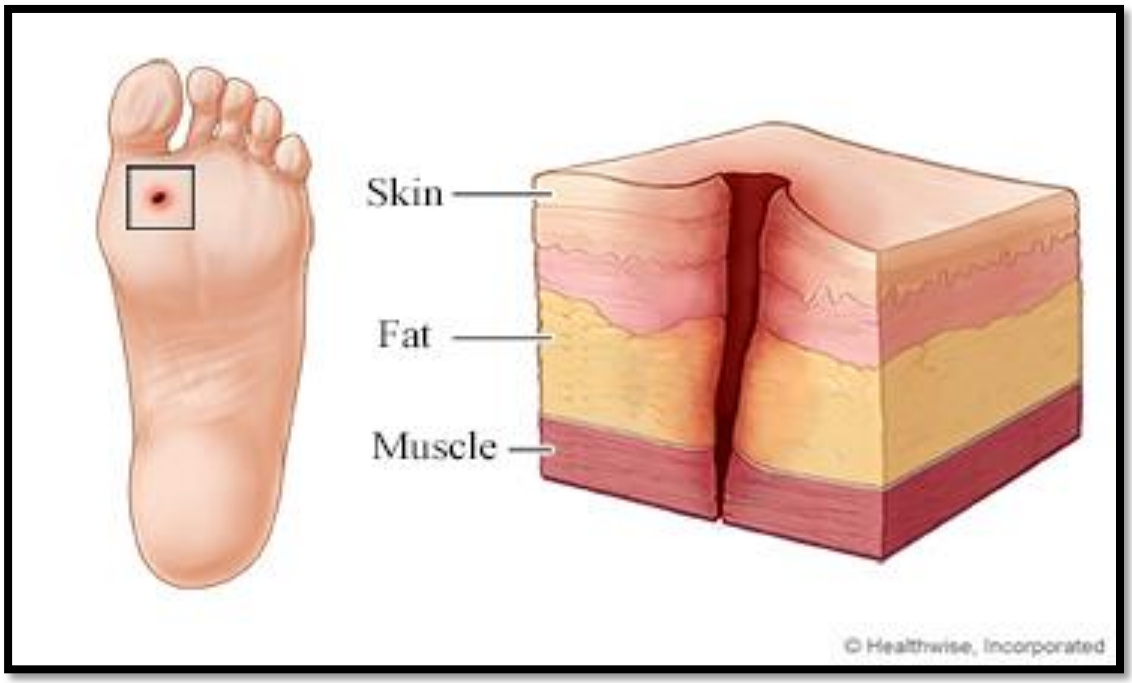

Identify the picture – Ambu Bag

    a) Name of Equipment
    b) Uses
    c) Parts (any Four)

Skin
Fat
Muscle
© Healthwise, Incorporated

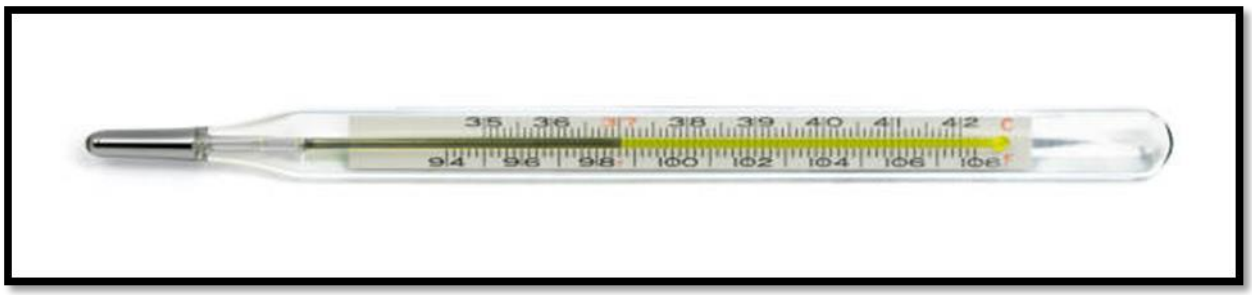

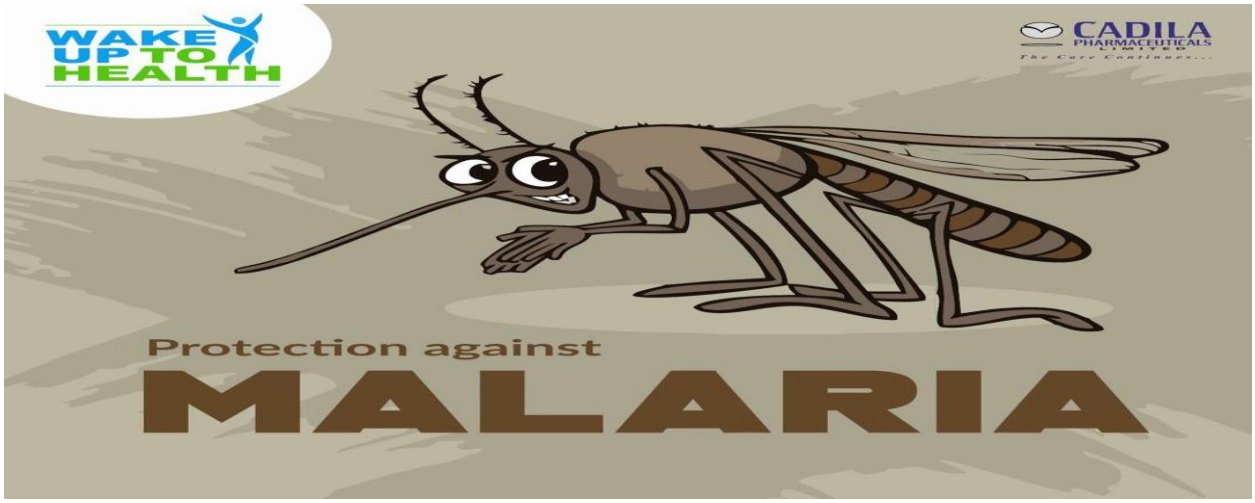
WAKE UP TO HEALTH
CADILA PHARMACEUTICALS LIMITED
Protection against
MALARIA

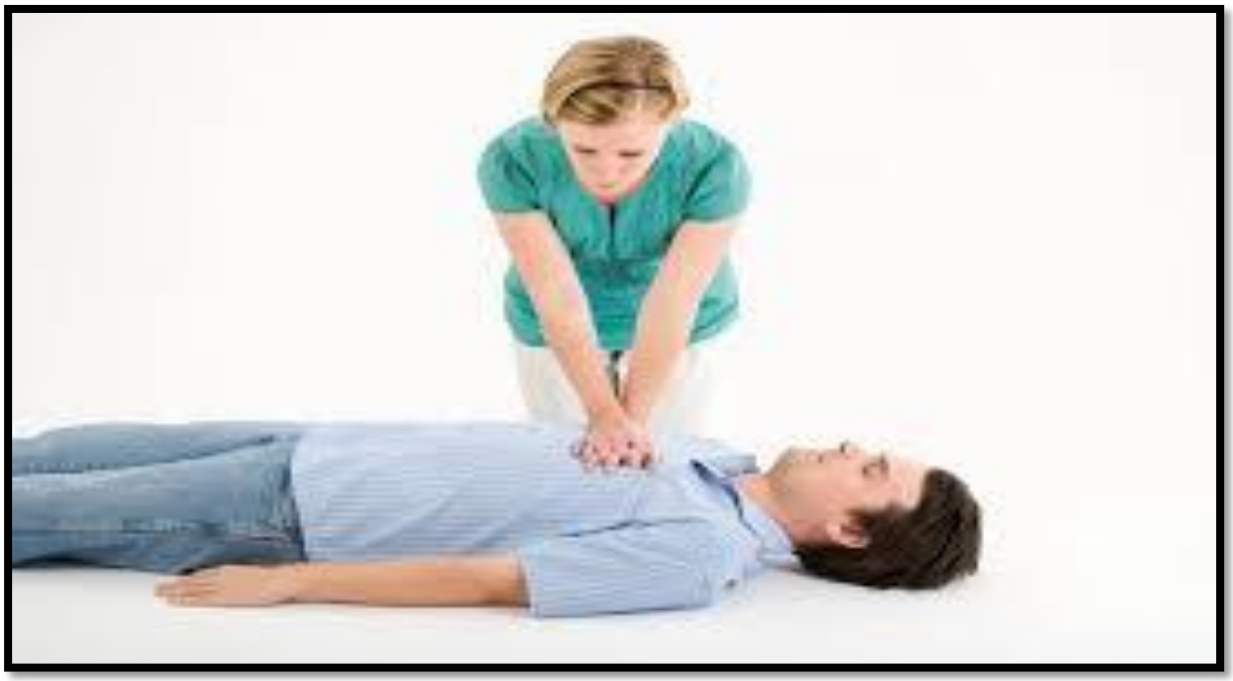

Paper III

1. Identify the picture - Egg

a) Rich in

b) Uses (Any Two)

C) Deficiencies

2. Identify the picture – Chest Circumference

a) Name of Procedure

b) Purpose (any Three)

3. Identify the picture – silicosis

a) Cause
b) Signs & Symptoms
c) Prevention (Any Two)

4. Identify the picture - Radio

a) Name of A.V Aid and type

b) Advantages (any two)

c) Disadvantages (any Two)

5..

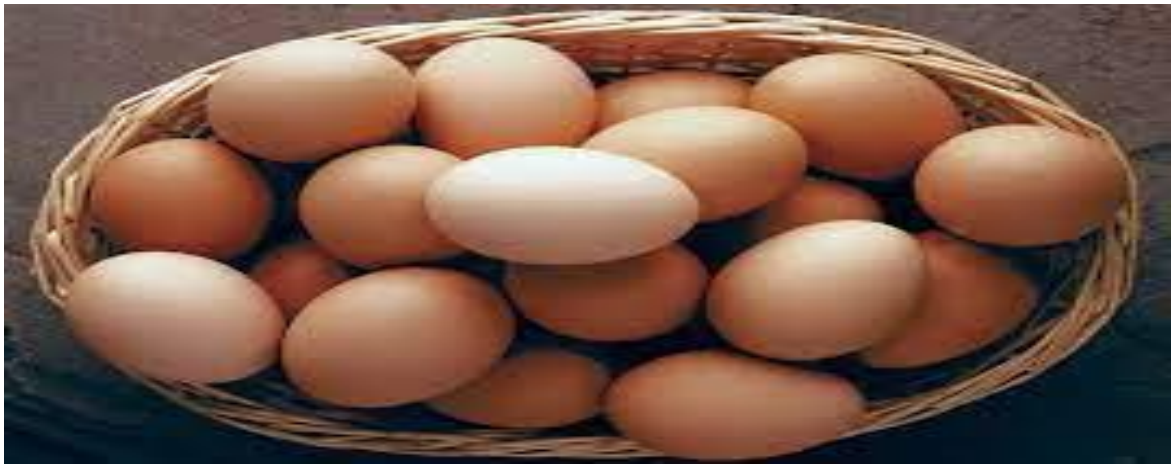

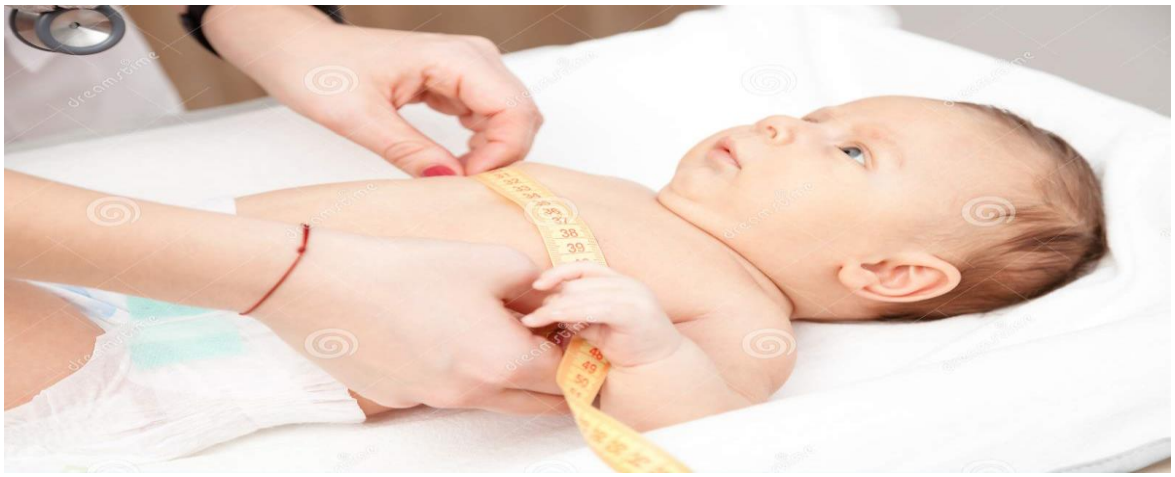

Identify the picture – Kwashiorkor

d) Cause
e) Signs & Symptoms
f) Prevention (Any Two)

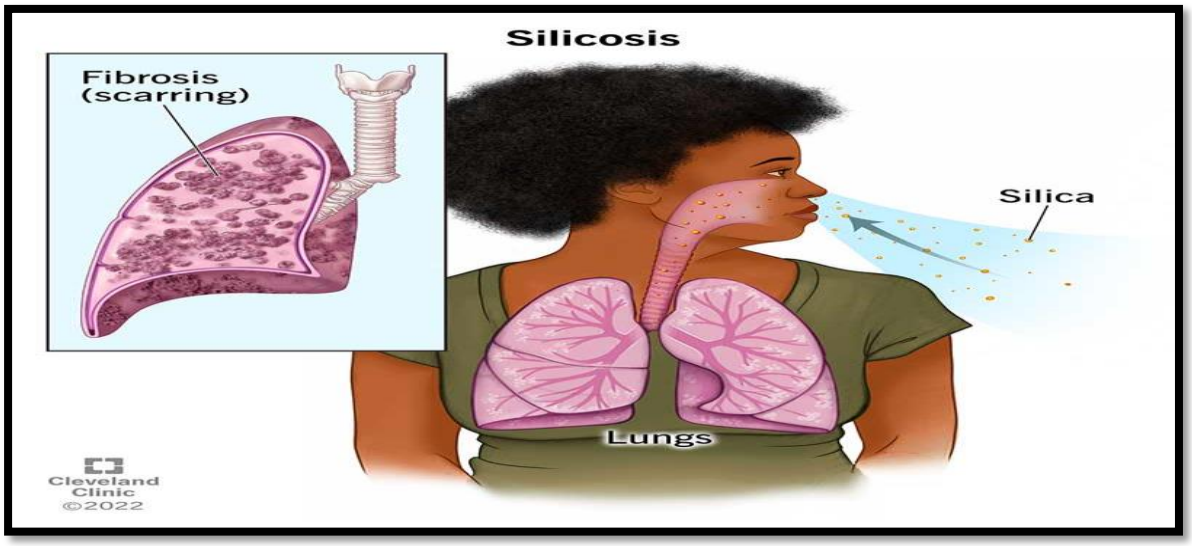
Silicosis
Fibrosis
(scarring)
Silica
Lungs
Cleveland
Clinic
©2022

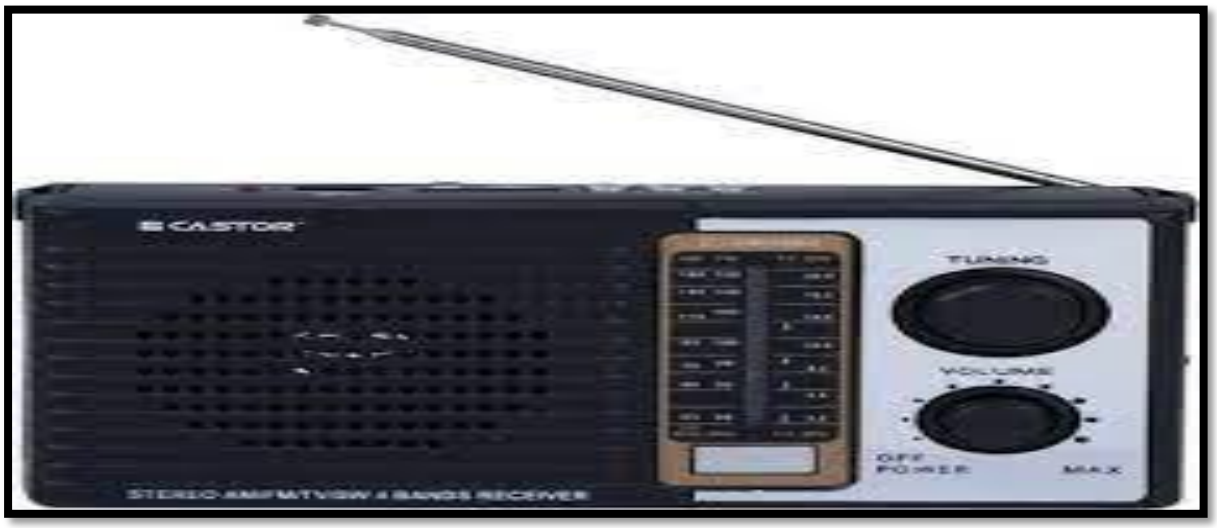
CASTOR
TUNING
VOLUME
OFF
POWER
MAX

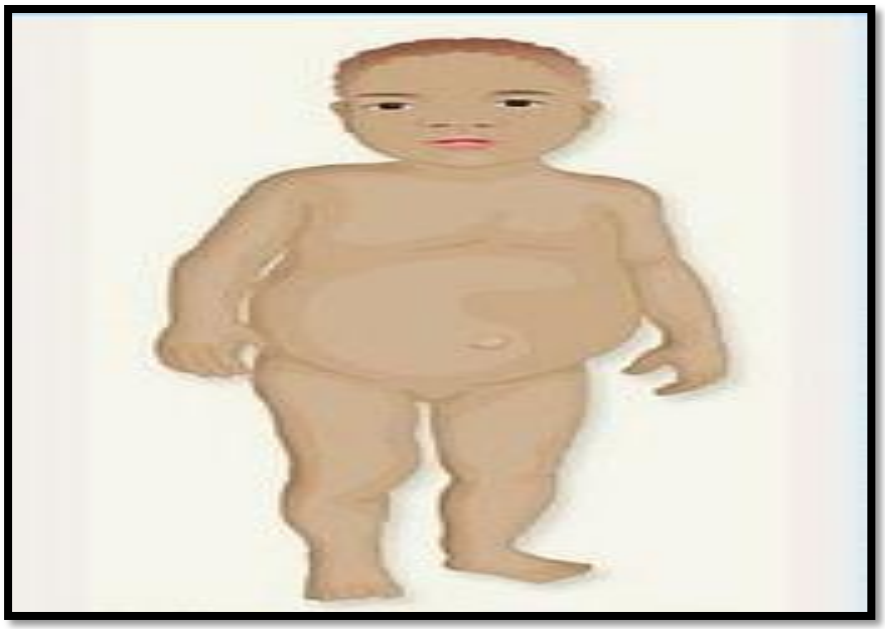